California Content Standards — Kindergarten
1.1 Compare two or more sets of objects (up to ten objects in each group) and identify which set is equal to, more than, or less than the other.

Student Exercise: Sets that Contain Different Numbers of Objects of Different Shape, Size and Color

Which of the sets contain the **most**?

Set A: Set B: Answer:

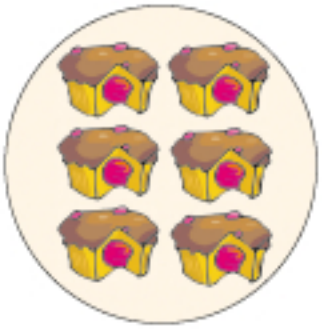
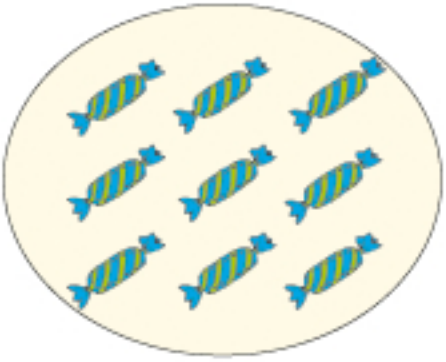

B

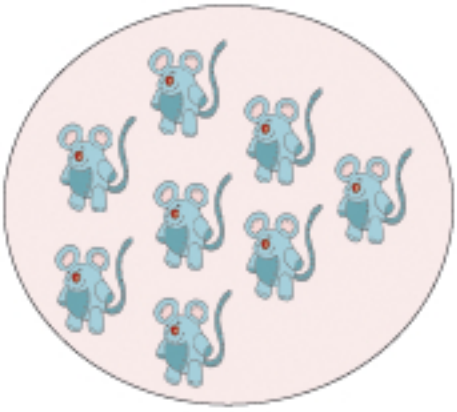
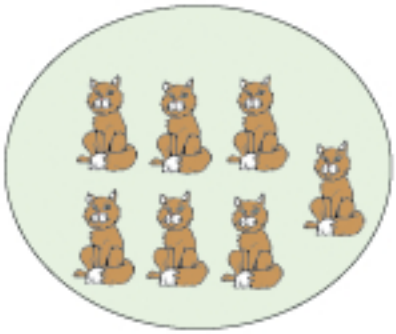

A

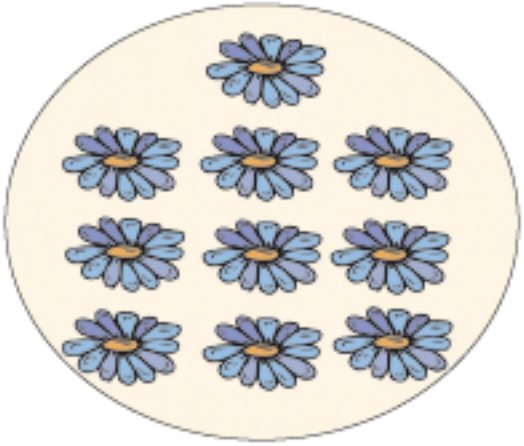
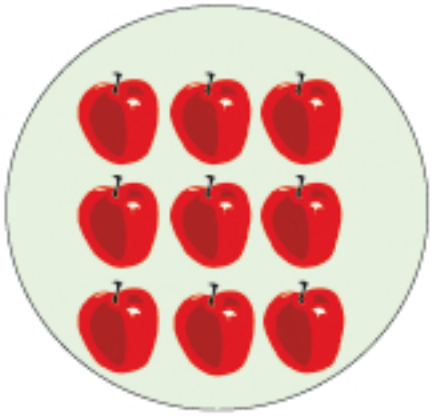

A